Rechnen mit TOM (Lernspiel)
Rechenstunde 4: Subtraktion bis 5 + Rückwärtszählen | www. planet-schule.de/x/tom4

Name: .....

Erdbeerrechnen: weniger – mehr

1.

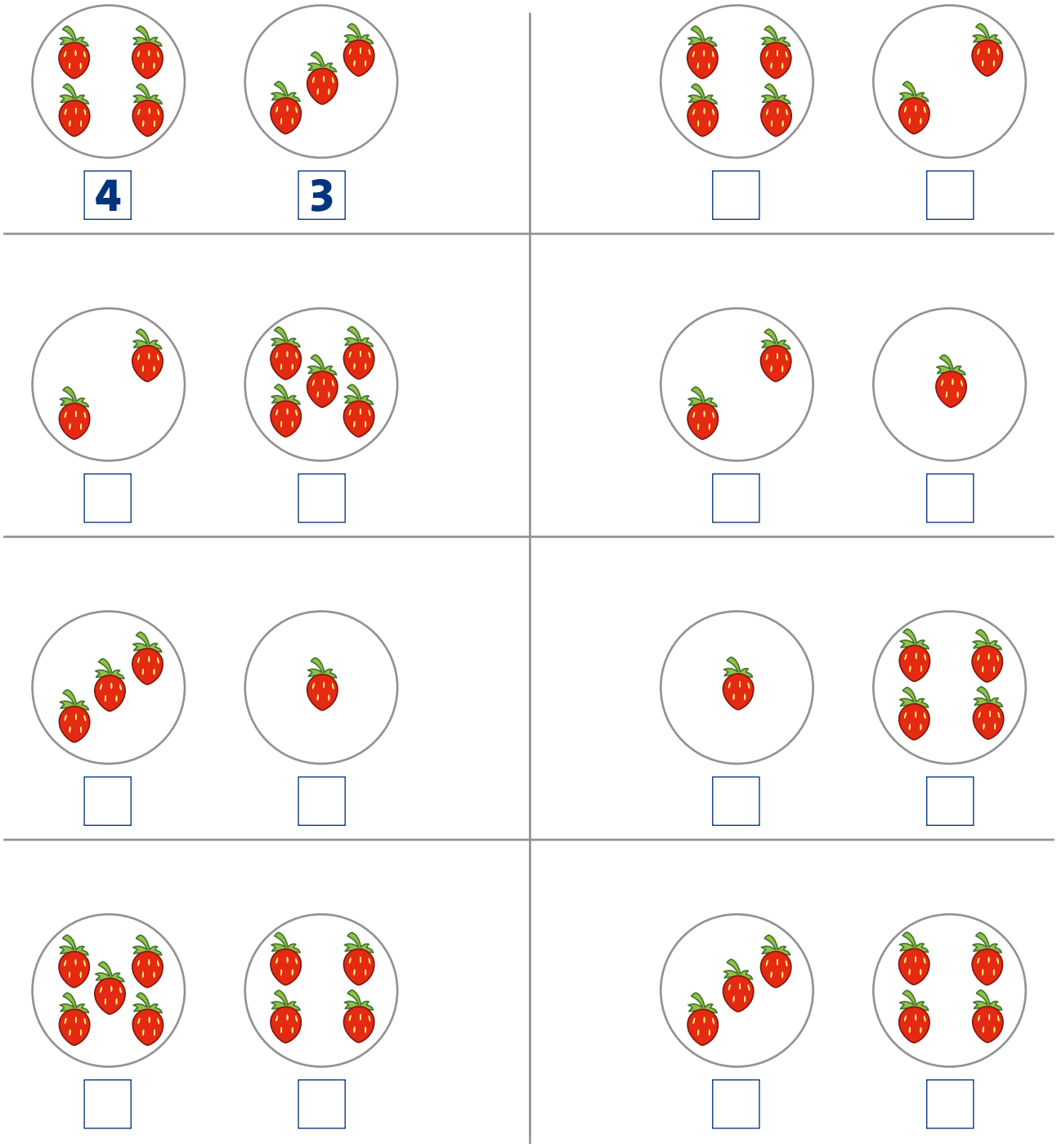

Zähle die Erdbeeren auf jedem Teller und schreibe die Zahl darunter.

2. Auf welchem Teller liegen mehr Erdbeeren? Male immer die größere Zahl bunt an.

© 2024 SWR, Hykade / Film Bilder